NAME _____ DATE _____ PERIOD _____

Worksheet 10-4 - PreAlgebra

Compare Populations

Compare the centers and variability of the two populations in each exercise. Round to the nearest tenth if necessary. Write an inference you can draw about the two populations.

1.

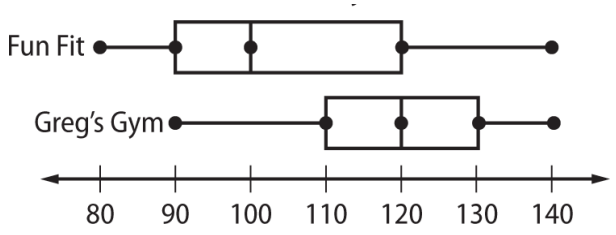

The double box plot shows the daily attendance for two fitness clubs for one month.

Fitness Club Daily Attendance

2.

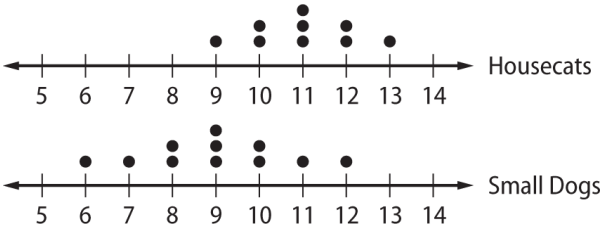

The double dot plot shows the weights in pounds of several housecats and small dogs.

Weights (lb)

3.

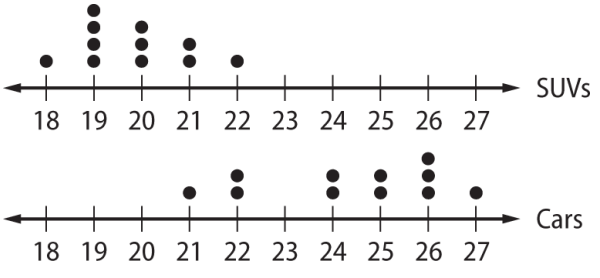

The double dot plot below shows the gas mileage, in miles per gallon, for several cars and SUVs.

Gas Mileage (mpg)

4.

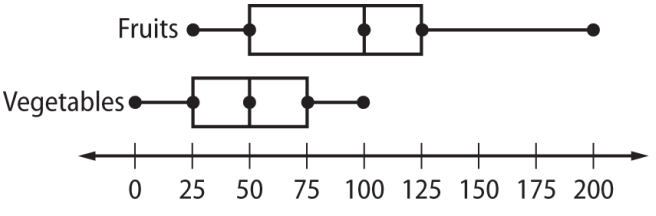

The double box plot shows the number of Calories per serving for various fruits and vegetables.

Calories per Serving